# How to Read a Climagraph - Latitude

A climagraph is a special kind of graph. It shows the average temperature and total precipitation (rain and snow) in each month at a place.

From this graph, you can see if the people in a place need furnaces, air conditioners, irrigation for their crops, or sprinklers for their lawns.

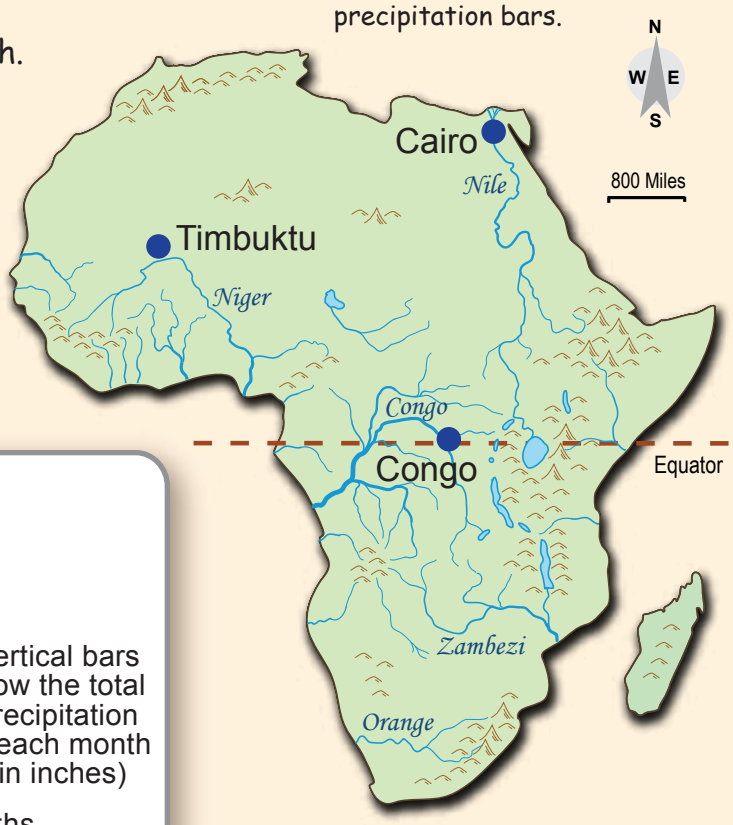

Focus on the precipitation bars.

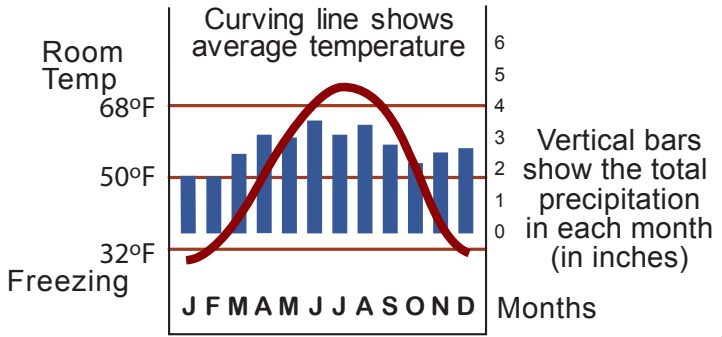

Here is the climagraph for Detroit:

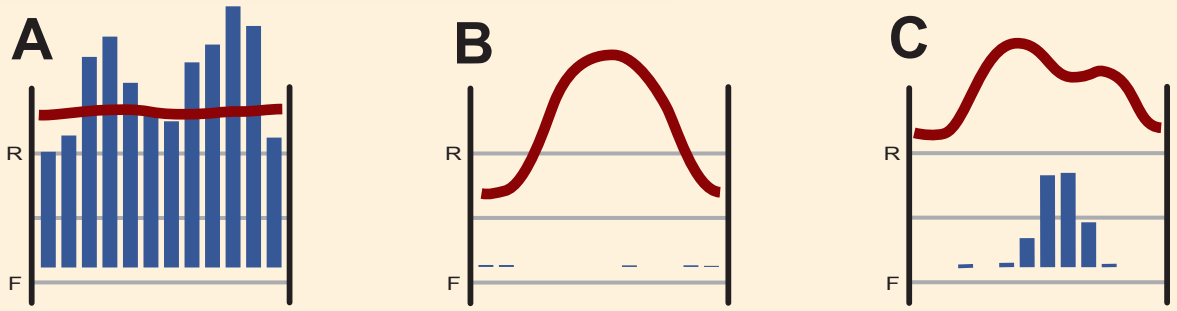


**1**. Which of these three climagraphs (circle: A B C ) is from a place in the desert around the Nile River near Cairo, Egypt? Why do you think so?

**2**. Which of these three climagraphs ( A B C ) is from the Equatorial rainforest, near the Congo River? Why do you think so?

**3**. Which of these three climagraphs ( A B C ) is from the tropical grassland near the old trading city of Timbuktu, Mali? Why do you think so?

©2015 P Gersmehl Teachers may copy for use in their classrooms. Contact pgersmehl@gmail.com regarding permission for any other use.